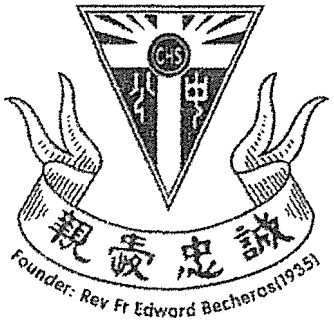

CATHOLIC HIGH SCHOOL

END-OF-YEAR EXAMINATION (2021)

PRIMARY FIVE

MATHEMATICS

PAPER 1

(BOOKLET A)

Name : _____( )

Class : Primary 5_____

Date : 27 October 2021

Total time for Booklet A and B : 1 h

15 questions

20 marks

Parent's signature : _____

INSTRUCTIONS TO CANDIDATES

Do not turn over this page until you are told to do so.

Follow all instructions carefully.

Answer all questions.

Shade your answers in the Optical Answer Sheet (OAS) provided.

The use of calculators is **NOT** allowed.

Booklet A and B consist of 13 printed pages excluding the cover page.

More papers on SeriousAboutSchool.com/OnlineExams

Questions **1** to **10** carry 1 mark each. Questions **11** to **15** carry 2 marks each. For each question, four options are given. One of them is the correct answer. Make your choice (1, 2, 3 or 4). Shade the oval (1, 2, 3 or 4) on the Optical Answer Sheet.
All diagrams are not drawn to scale. (20 marks)

---

1. Which of the following is three million, four hundred thousand and twenty in numerals?

   (1) 3 000 420

   (2) 3 100 420

   (3) 3 400 020

   (4) 3 401 020

---

2. Find the value of 48 000 ÷ 200

   (1) 24

   (2) 240

   (3) 2400

   (4) 24 000

---

3. Which of the following is the same as 10 m 5 cm?

   (1) 105 cm

   (2) 150 cm

   (3) 1005 cm

   (4) 1050 cm

---

4. Express 0.08 as a percentage.

   (1) 8%

   (2) 0.8%

   (3) 80%

   (4) 800%

More papers on SeriousAboutSchool.com/OnlineExams

5. Express $6\frac{1}{7}$ as an improper fraction.

(1) $\frac{13}{7}$

(2) $\frac{42}{7}$

(3) $\frac{43}{6}$

(4) $\frac{43}{7}$

---

6. Find the volume of a cube of edge 4 cm.

(1) 12 cm^3

(2) 16 cm^3

(3) 32 cm^3

(4) 64 cm^3

More papers on SeriousAboutSchool.com/OnlineExams

7.

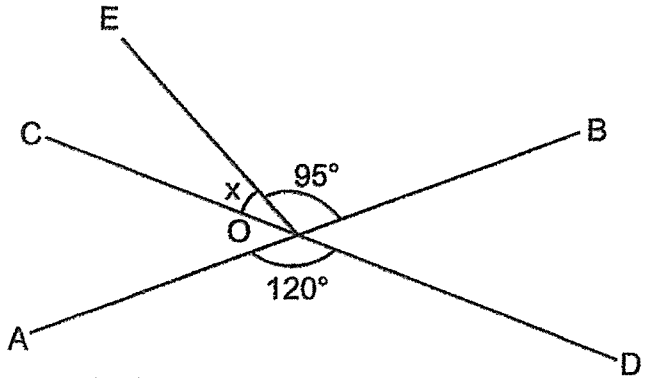

Line AB and CD are straight lines. ∠AOD = 120° and ∠BOE = 95°. Find ∠x.

(1) 25°

(2) 35°

(3) 60°

(4) 85°

---

8 There are 100 coloured balls. 55 of the balls are purple and the rest are yellow. What is the ratio of the number of purple balls to the number of yellow balls? Express your answer in its simplest form.

(1) 9 : 11

(2) 9 : 20

(3) 11 : 9

(4) 11 : 20

More papers on SeriousAboutSchool.com/OnlineExams

9. A container can hold $\frac{1}{5}$ kg of flour. How many kilograms of flour can 9 such containers hold?

(1) $1\frac{4}{5}$ kg

(2) $9\frac{1}{5}$ kg

(3) 14 kg

(4) 4 kg

10.

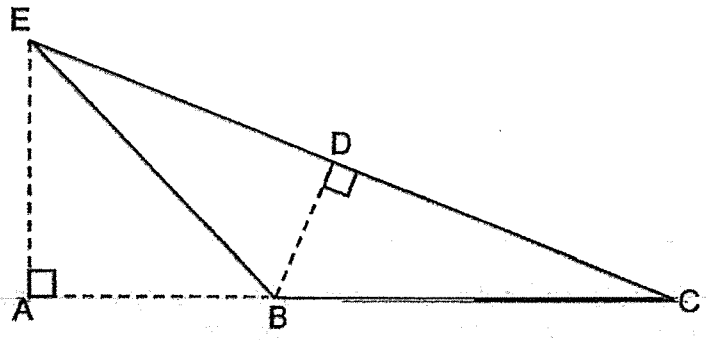

In the figure below, given that EA is the height of Triangle EBC, which is the base of Triangle EBC?

(1) AC

(2) BC

(3) EC

(4) BD

---

11. The ratio of the number of Economy Class seats to the number of Premium Class seats in an aeroplane is 5 : 3. There are 112 more Economy Class seats than Premium Class seats. How many Economy Class seats and Premium Class seats are there altogether in the aeroplane?

(1) 56

(2) 168

(3) 280

(4) 448

More papers on SeriousAboutSchool.com/OnlineExams

12. Julien had $300. He spent 30% of his money on a bag and 10% of his money on a pouch. How much money did he spend in all?

(1) $40

(2) $90

(3) $120

(4) $180

13.

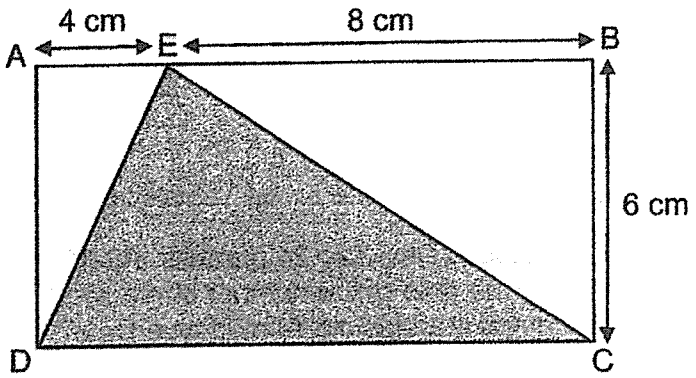

ABCD is a rectangle. Point E lies on line AB. AE is 4 cm. EB is 8 cm. Find the area of the shaded triangle.

(1) 12 cm^2

(2) 36 cm^2

(3) 48 cm^2

(4) 72 cm^2

More papers on SeriousAboutSchool.com/OnlineExams

14.

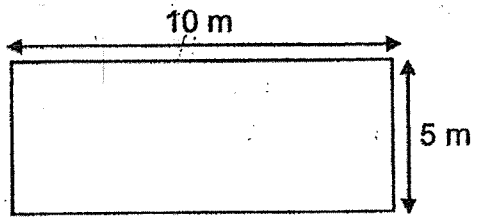

Jerry wanted to build a wooden fence around his rectangular field as shown below. Each metre of fence cost $12. How much would it cost him to build a fence around his rectangular field?

(1) $120

(2) $180

(3) $360

(4) $600

---

15. Ahmad had 16 marbles and Devi had 24 marbles. After Ahmad gave some of his marbles to Devi, the ratio of the number of marbles Ahmad and Devi had was 1 : 3. How many marbles did Ahmad give Devi?

(1) 6

(2) 8

(3) 10

(4) 4

END OF BOOKLET A

More papers on SeriousAboutSchool.com/OnlineExams

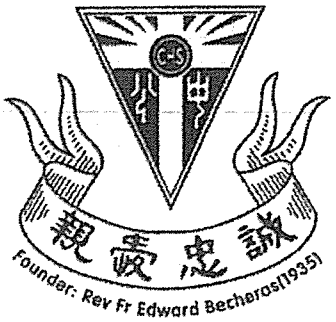

CATHOLIC HIGH SCHOOL

END-OF-YEAR EXAMINATION (2021)

PRIMARY FIVE

MATHEMATICS

PAPER 1

(BOOKLET B)

Name : _____( )

Class : Primary 5_____

Date : 27 October 2021

Total time for Booklet A and B : 1 h

15 questions

25 marks

Parent's signature : _____

BOOKLET A	20
BOOKLET B	25
Total Marks	45

INSTRUCTIONS TO CANDIDATES

Do not turn over this page until you are told to do so.

Follow all instructions carefully.

Answer all questions.

Shade your answers in the Optical Answer Sheet (OAS) provided.

The use of calculators is **NOT** allowed.

Booklet A and B consist of 13 printed pages excluding the cover page.

More papers on SeriousAboutSchool.com/OnlineExams

Questions **16** to **20** carry 1 mark each. Write your answers in the spaces provided. For questions which require units, give your answers in the units stated. All diagrams are not drawn to scale. (5 marks)

Do not write in this space

16.

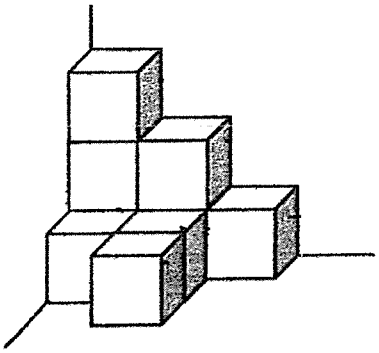

The solid shown below is formed using some unit cubes.
How many unit cubes are used to form the solid?

Ans:_____

17. Find the value of 16 x 4 – 5 + 10

Ans:_____

18. Express 6.06 ℓ in cubic centimetres.

Ans:_____ cm^3

More papers on SeriousAboutSchool.com/OnlineExams

Do not write in this space

19. Express $3\frac{1}{20}$ as a decimal.

Ans:_____

20. Find the value of 7.6 x 80

Ans:_____

Total marks for questions 16 to 20

5

More papers on SeriousAboutSchool.com/OnlineExams

Questions **21** to **30** carry 2 marks each. Show your working clearly and write your answers in the spaces provided. For questions which require units, give your answers in the units stated. All diagrams are not drawn to scale.

(20 marks)

Do not write in this space

21. Find the value of $13 \div 7$. Give your answer to 2 decimal places.

Ans:_____

22. What is the missing number in the blank?

$14 : 21 =$ _____ $: 9$

Ans:_____

23. $\frac{2}{7}$ of a garden was planted with roses. $\frac{1}{3}$ of the roses were white and the rest of the roses were red. What fraction of the garden was planted with red roses?

Ans:_____

More papers on SeriousAboutSchool.com/OnlineExams

24.

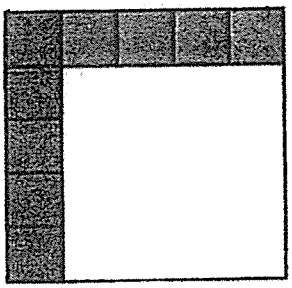

The figure below is made up of 9 identical small squares and 1 big square. What percentage of the figure is shaded?

Do not write in this space

Ans:_____ %

25.

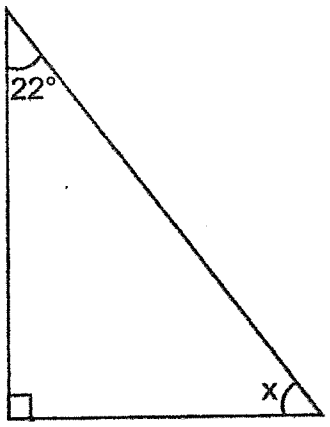

The figure below shows a right-angled triangle. Find ∠x.

Ans:_____ °

More papers on SeriousAboutSchool.com/OnlineExams

26.

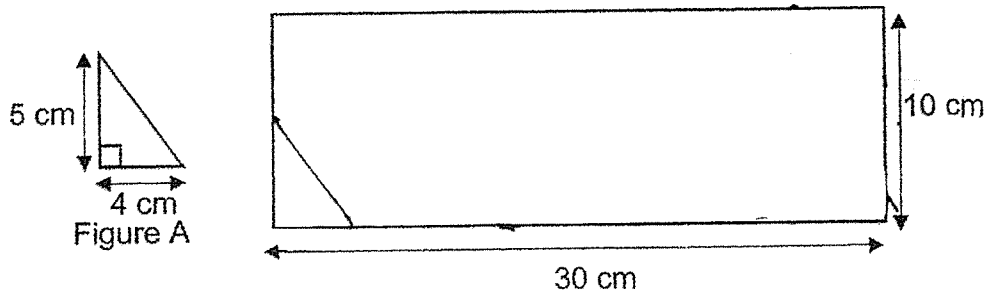

Figure A is a right-angled triangle. What is the maximum number of Figure A that can be cut out from the rectangle as shown below?

Do not write in this space

Ans: _____

27. The table below shows the charges for a taxi ride.

First 1 km	$3.10
Every additional 500 m or less	$0.30

Gary took a taxi from his office to his home. The distance from his office to his home is 2.1 km. How much did he pay for the taxi ride?

Ans: $ _____

More papers on SeriousAboutSchool.com/OnlineExams

28.

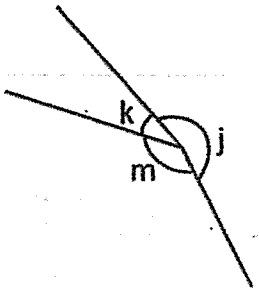

In the figure below, $\angle k = 42°$. $\angle m$ is thrice that of $\angle k$. Find $\angle j$.

Do not write in this space

Ans: _____ °

29. Meng En spent \$120 of his savings on a watch and $\frac{1}{3}$ of his remaining money on a book. He had $\frac{1}{2}$ of his savings left. How much was his savings at first?

Ans: \$ _____

More papers on SeriousAboutSchool.com/OnlineExams

30. This year, the ratio of John's age to Mary's age is 3 : 5. Mary is 6 years older than John.

Each of the statements below is either true, false or not possible to tell from the information given. For each statement, put a tick (√) to indicate your answer.

	Statement	True	False	Not possible to tell
(a)	In 3 years' time, Mary will be 9 years older than John.			
(b)	Next year, the total age of John and Mary is 26 years old.			

Do not write in this space

Total marks for questions 21 to 30

20

END OF BOOKLET B
END OF PAPER 1

More papers on SeriousAboutSchool.com/OnlineExams

CATHOLIC HIGH SCHOOL

END-OF-YEAR EXAMINATION (2021)

PRIMARY FIVE

MATHEMATICS

PAPER 2

Name : _____ ( )

Class : Primary 5_____

Date : 27 October 2021

Total time : 1 h 30 min

17 questions

55 marks

Parent's signature : _____

PAPER 1 BOOKLET A	20
PAPER 1 BOOKLET B	25
PAPER 2	55
Total Marks	100

INSTRUCTIONS TO CANDIDATES

Do not turn over this page until you are told to do so.

Follow all instructions carefully.

Answer all questions.

Write your answers in this booklet.

The use of an approved calculator is expected, where appropriate.

This booklet consists of 15 printed pages excluding the cover page.

More papers on SeriousAboutSchool.com/OnlineExams

Questions **1** to **5** carry 2 marks each. Show your working clearly in the space below each question and write your answers in the spaces provided. For questions which require units, give your answers in the units stated.
All diagrams are not drawn to scale. (10 marks)

Do not write in this space

1. Suranti had $90 000 in her bank account. The bank paid 3.5% interest at the end of the year. She did not withdraw any of her savings for the year. How much money did she have at the end of the year?

Ans: $ _____

2. Mrs Lim bought $5\frac{1}{5}$ kg of meat. She used some meat to make a meat pie and had $3\frac{1}{2}$ kg of meat left. How much meat did she use to make the meat pie?

Ans: _____ kg

More papers on SeriousAboutSchool.com/OnlineExams

3.

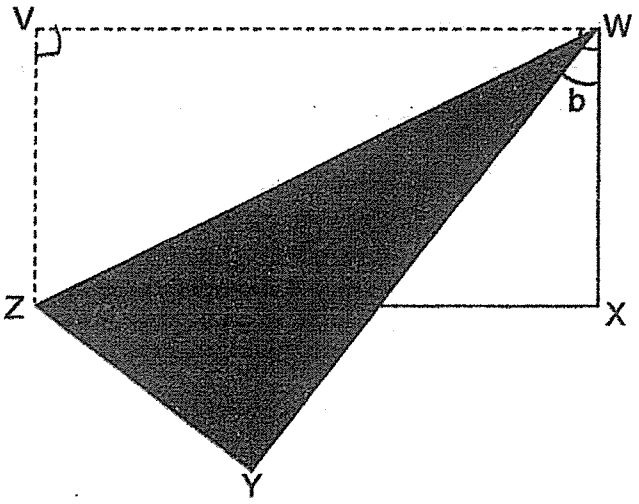

A rectangular piece of paper was folded along line ZW as shown below. ∠WZY is 73°. Find ∠b.

Do not write in this space

Ans:_____ °

4.

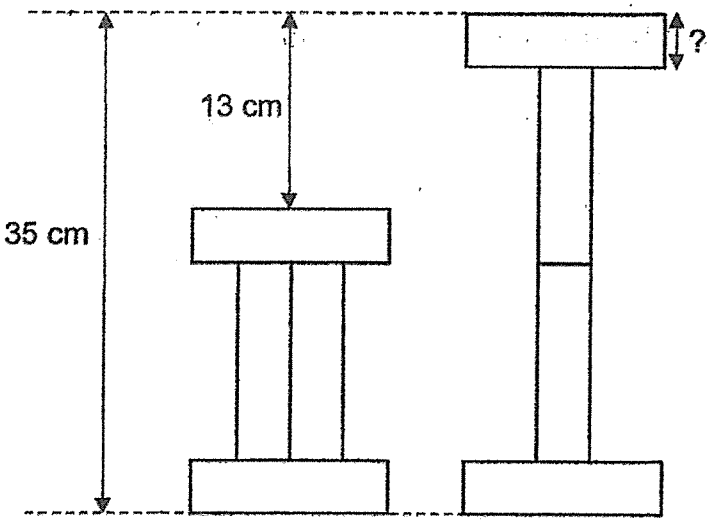

The figure below shows 8 identical rectangles arranged differently in 2 stacks. Find the breadth of a rectangle.

Ans:_____ cm

More papers on SeriousAboutSchool.com/OnlineExams

5. The following solid is made up of 8 cubes. Draw the top view and the front view of the solid.

Do not write in this space

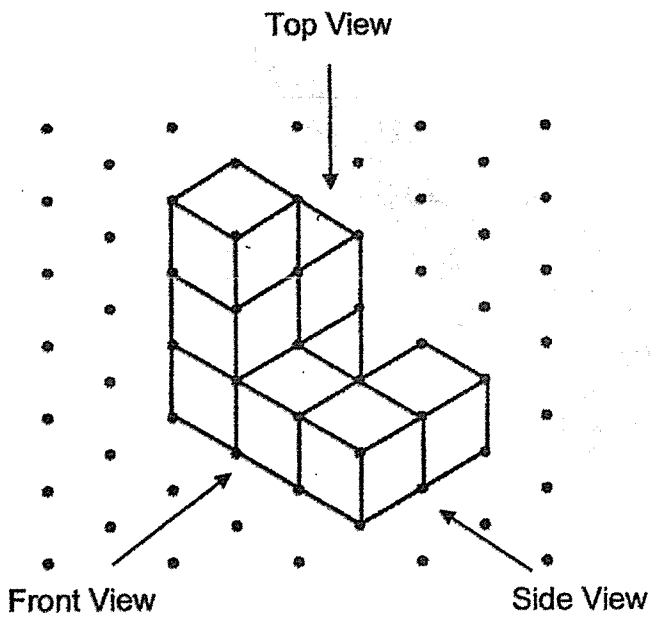

Top View

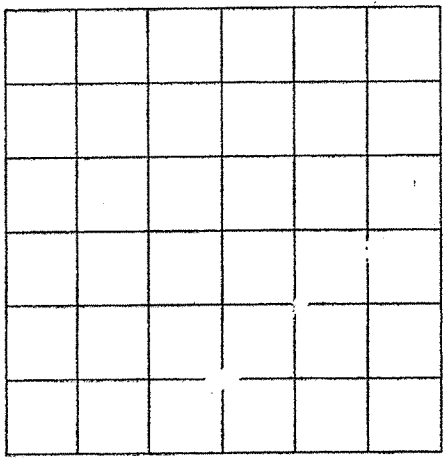

Front View

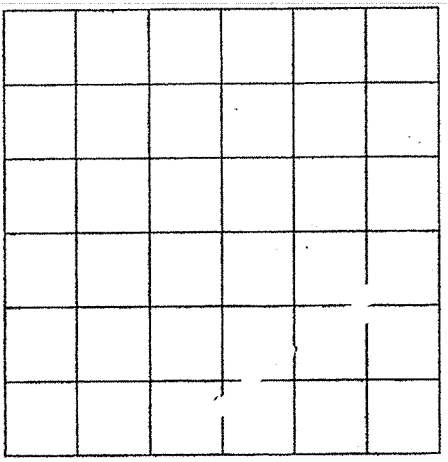

More papers on SeriousAboutSchool.com/OnlineExams

For questions **6** to **17**, show your working clearly in the space provided for each question and write your answers in the spaces provided. The number of marks available is shown in brackets [ ] at the end of each question or part-question.

(45 marks)

Do not write in this space

6. Florence had 80 more stamps than Mandy. After Florence gave 95 stamps to Mandy, Mandy had twice as many stamps as Florence. How many stamps did Florence have at first?

Ans:_____ [3]

More papers on SeriousAboutSchool.com/OnlineExams

7. A group of 3 boys and 8 girls went to a party. Each boy received the same number of candies and each girl was given 2 more candies than each boy. The group received a total of 82 candies. How many candies did each boy receive?

Do not write in this space

Ans:_____ [3]

More papers on SeriousAboutSchool.com/OnlineExams

8.

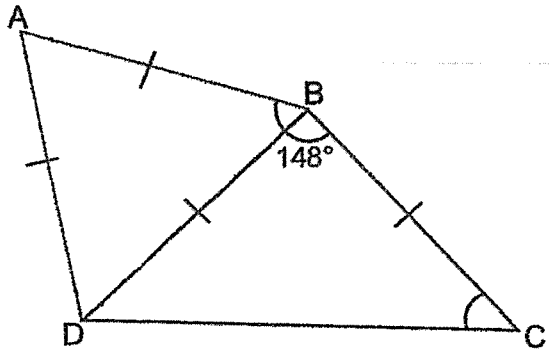

The figure ABCD shown below is made up of an equilateral triangle ABD and an isosceles triangle BCD. ∠ABC = 148°. Find ∠BCD.

Do not write in this space

Ans:_____ [3]

More papers on SeriousAboutSchool.com/OnlineExams

9. Alan and Ben had \$2145 in total. After Alan spent $\frac{6}{7}$ of his money and Ben spent $\frac{1}{5}$ of his money, they had an equal amount of money left. How much money did each of them have left?

Do not write in this space

Ans:_____ [3]

More papers on SeriousAboutSchool.com/OnlineExams

10. 7 identical pairs of shorts cost the same as 11 identical T-shirts. Each pair of shorts cost $3.80 more than each T-shirt. What was the cost of a pair of shorts?

Do not write in this space

Ans:_____ [3]

More papers on SeriousAboutSchool.com/OnlineExams

11.

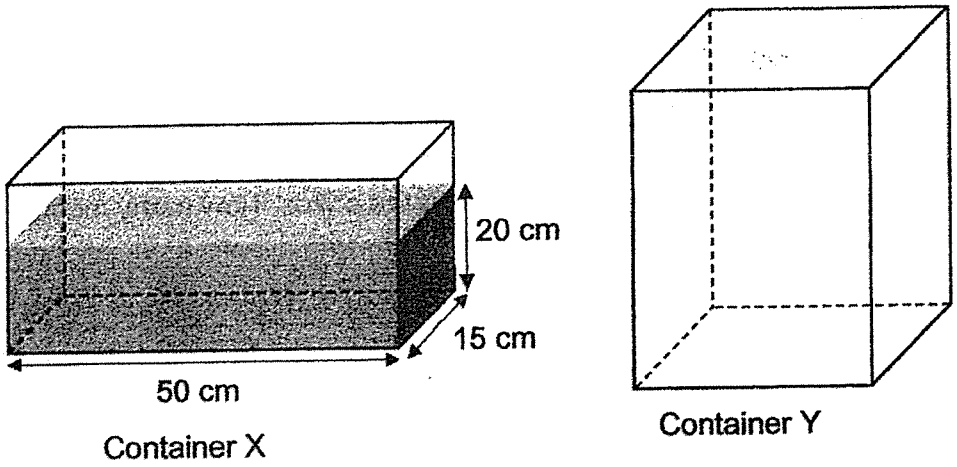

X and Y are two rectangular containers. Container X is filled with water as shown in the diagram below. Container Y is empty. All the water from Container X is poured into Container Y, without spilling. In the end, Container Y is $\frac{5}{6}$-filled with water.

Do not write in this space

(a) What is the volume of water in Container X?

(b) What is the capacity of Container Y?

Ans: (a) _____ [2]

(b) _____ [2]

More papers on SeriousAboutSchool.com/OnlineExams

12. The ratio of the number of small prizes to medium prizes to large prizes bought for a lucky draw was 8 : 3 : 1. The table below shows the cost of the different prizes.

Do not write in this space

Prizes	Costs of each prize
Small prize	$2
Medium prize	$5
Large Prize	$10

A total of $1066 was spent on buying the prizes. How many medium prizes were there in the lucky draw?

Ans: _____ [4]

More papers on SeriousAboutSchool.com/OnlineExams

13.

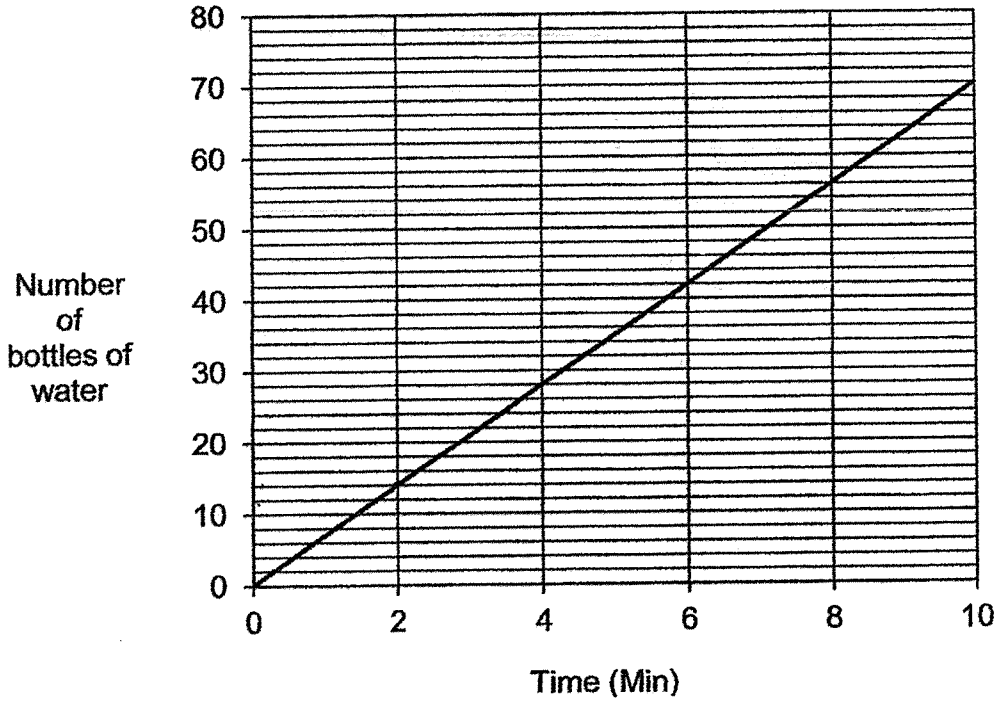

The line graph shows the number of bottles of water sealed over 10 minutes.

(a) How many bottles of water were sealed in 1 minute?

(b) At this rate, how many minutes would it take to seal 140 bottles of water?

Ans: (a) _____ [2]

(b) _____ [2]

More papers on SeriousAboutSchool.com/OnlineExams

14. Kelly and Laura had savings of $150 Laura and Joseph had savings of $180. Joseph had 3 times as much savings as Kelly.

(a) How much savings did Kelly have?

(b) Laura and Kelly continued to save on top of what they already had. They did not spend their money. Both of them started saving from the same day. Laura saved $5 a day and Kelly saved $9 a day. How many days would it take for their savings to be the same?

Do not write in this space

Ans: (a) _____ [2]

(b) _____ [2]

More papers on SeriousAboutSchool.com/OnlineExams

Do not write in this space

15. A baker baked some muffins in the morning. He sold $\frac{1}{4}$ of his muffins in the morning. He sold $\frac{4}{7}$ of his remaining muffins in the afternoon and the rest of his muffins in the evening. He sold each muffin at \$2 and he collected \$144 from the evening sales of his muffins.

(a) How many muffins did he sell in the evening?

(b) How many muffins did he bake?

Ans: (a) _____ [2]

(b) _____ [3]

More papers on SeriousAboutSchool.com/OnlineExams

16. An egg seller had 2070 eggs. 20% of the eggs broke during delivery. He threw the broken eggs away and packed the rest of the eggs in cartons. Each carton contained either 6 or 12 eggs. He packed 181 cartons of eggs.

(a) How many eggs were packed in cartons?

(b) How many cartons of eggs contained 6 eggs?

Do not write in this space

Ans: (a) _____ [2]

(b) _____ [3]

More papers on SeriousAboutSchool.com/OnlineExams

Do not write in this space

17.

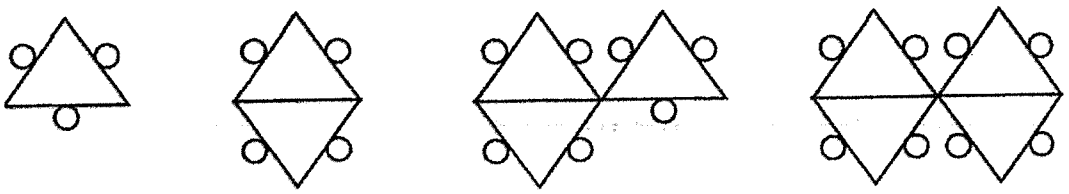

Figure 1 Figure 2 Figure 3 Figure 4

The first four figures of a pattern are shown below.

The table below shows the number of triangles and circles used for each figure.

Figure Number	Number of triangles	Number of circles	Total number of triangles and circles
1	1	3	4
2	2	4	6
3	3	7	10
4	4	8	12
5			16

[2]

(a) Complete the table for Figure 5.

(b) Find the total number of triangles and circles for Figure 15.

Ans: (b) _____ [2]

END OF PAPER 2

More papers on SeriousAboutSchool.com/OnlineExams